0203 565 0539
www.trefoiltutors.co.uk
office@trefoiltutors.co.uk

TREFOIL TUTORS

Reflection

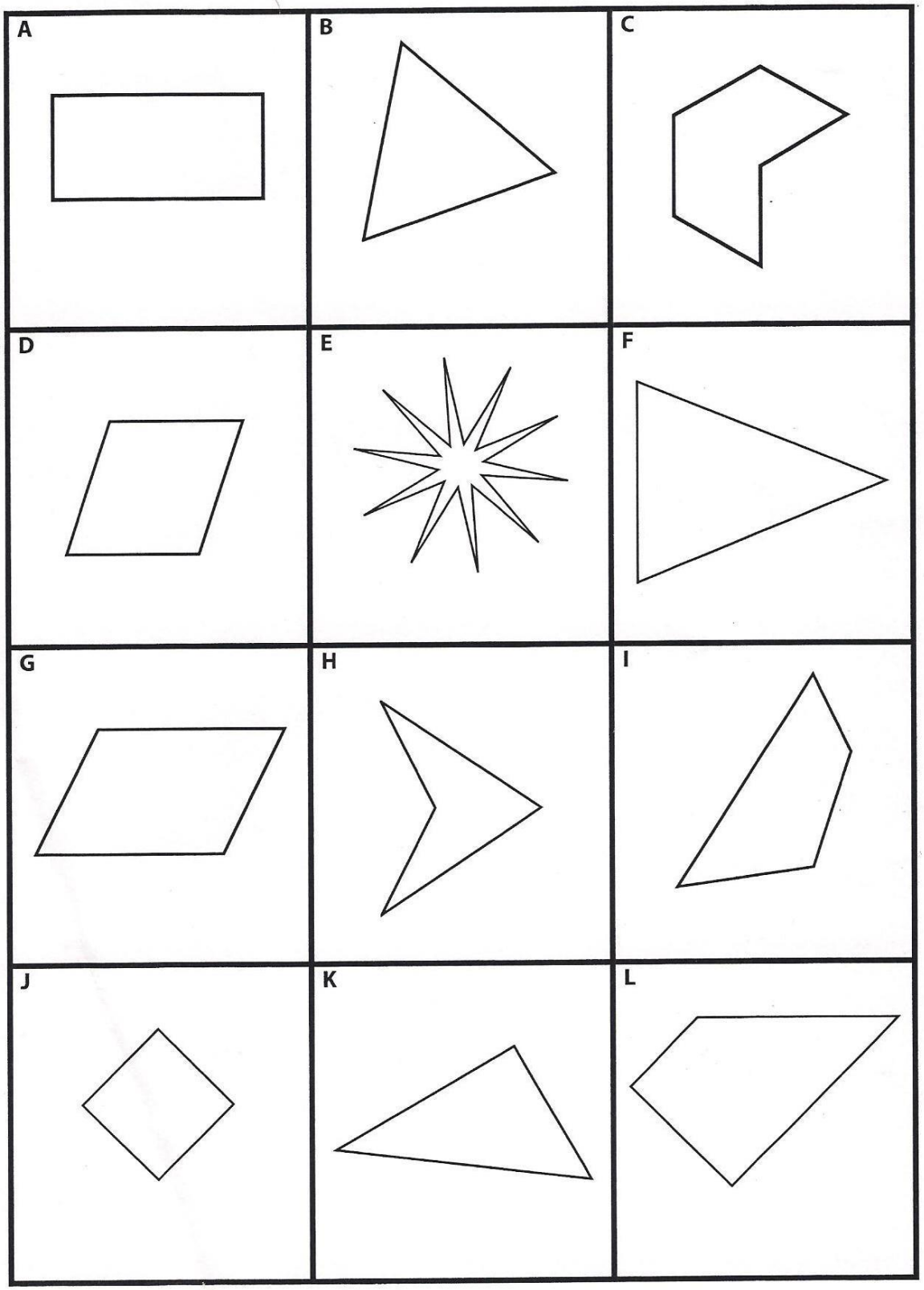

For each shape:

a) **Write down whether it is symmetrical or not**
b) **If it is, how many lines of symmetry does it have?**